विद्या सवर्थि साधिका

ANANDALAYA

Weekly Test II

Class : II

Subject: MATHEMATICS M.M: 20

Date : 20/10/ 2015 Time: 1 Hour

Name : _____ Section: _____ Roll No. ____

Q.1 Look at the following and write the number name: 2

a)

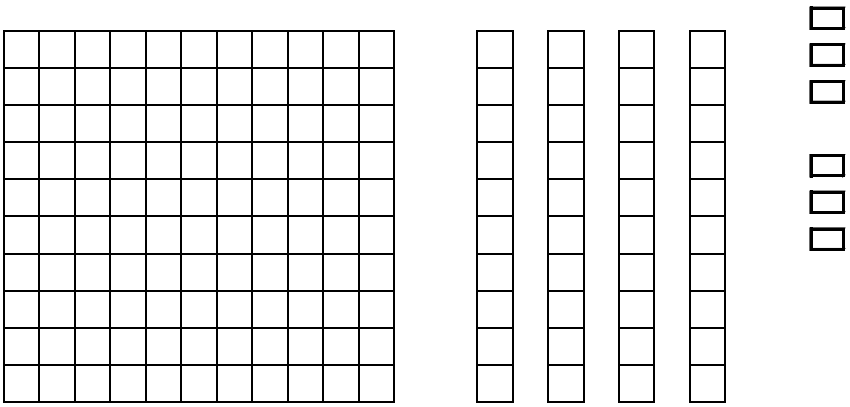

b) 600 + 90 + 7 =

Q.2 Fill in the blanks: 2

a) The place value of 4 in the numeral 743 is _____.

b) The number just after 899 is _____.

c) 20 + 500 + 8 = _____.

d) 5 more than 300 is _____.

Q.3 Find the sum: 3

a) 28 + 56 b) 135 + 213

Q.4 Find the difference: 3

a) 81 – 48 b) 769 – 234

Q.5 Arrange the given numbers in ascending order: 1

911 901 910 91

Q.6 Put >, < or = in the box: 2

a) 100 + 5 ☐ 1hundred 5 tens

b) Number just before 1000 ☐ 900 + 90 + 9

Q.7 Saanvi was given a Maths HW. Read the questions and help her by completing it. 2

a)

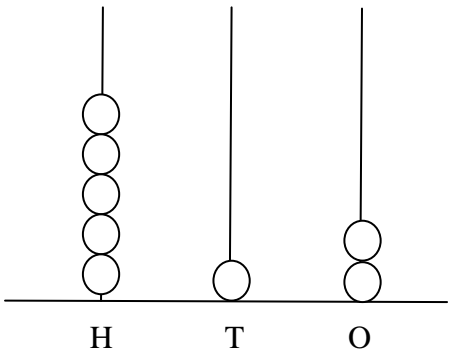

Draw beads on the abacus to make the number 10 more than the given number.

b)

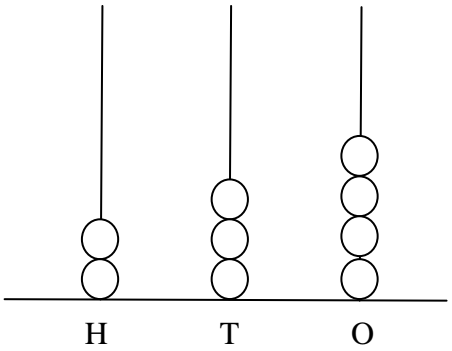

Draw beads on the abacus to make the number 100 more than the given number.

Q.8 In a hall there were 95 people, out of which 49 were men. How many women were there in the hall? 2

Q.9 Sonu had two problems to solve. He is not sure for which he has to add and for which he has to subtract. Read the questions carefully and write the correct symbol "+" or "-"in the box for Sonu. 2

a) Shriya read 56 pages of a book and Priya read 67 pages of the same book. Who read more pages and by how much? ☐

b) In a library there were 525 books. The librarian bought 175 books more. How many books are there in the library now? ☐

Q.10 Using the digits 7, 2 and 0 make any two 3-digit numbers. 1